TUTELAGE STUDY
WORLD'S LOCAL EDUCATION CONSULTANT

Test Booklet Code

HH

*This Booklet contains **24** pages.*

Do not open this Test Booklet until you are asked to do so.

Read carefully the Instructions on the Back Cover of this Test Booklet.

Important Instructions :

1. The Answer Sheet is inside this Test Booklet. When you are directed to open the Test Booklet, take out the Answer Sheet and fill in the particulars on **Side-1** and **Side-2** carefully with **blue/black** ball point pen only.
2. The test is of **3 hours** duration and this Test Booklet contains **180** questions. Each question carries **4** marks. For each correct response, the candidate will get **4** marks. For each incorrect response, **one mark** will be deducted from the total scores. The maximum marks are 720.
3. Use **Blue/Black Ball Point Pen only** for writing particulars on this page/marking responses.
4. Rough work is to be done on the space provided for this purpose in the Test Booklet only.
5. **On completion of the test, the candidate must hand over the Answer Sheet to the Invigilator before leaving the Room/Hall. The candidates are allowed to take away this Test Booklet with them.**
6. The CODE for this Booklet is **HH**. Make sure that the CODE printed on **Side-2** of the Answer Sheet is the same as that on this Test Booklet. In case of discrepancy, the candidate should immediately report the matter to the Invigilator for replacement of both the Test Booklet and the Answer Sheet.
7. The candidates should ensure that the Answer Sheet is not folded. Do not make any stray marks on the Answer Sheet. Do not write your Roll No. anywhere else except in the specified space in the Test Booklet/Answer Sheet.
8. Use of white fluid for correction is ***not*** permissible on the Answer Sheet.

Name of the Candidate (in Capitals) : _____

Roll Number : in figures _____

: in words _____

Centre of Examination (in Capitals) : _____

Candidate's Signature : _____ Invigilator's Signature : _____

Facsimile signature stamp of
Centre Superintendent : _____

1. Current sensitivity of a moving coil galvanometer is 5 div/mA and its voltage sensitivity (angular deflection per unit voltage applied) is 20 div/V. The resistance of the galvanometer is

(1) 250 Ω

(2) 40 Ω

(3) 500 Ω

(4) 25 Ω

2. A metallic rod of mass per unit length 0·5 kg m^{-1} is lying horizontally on a smooth inclined plane which makes an angle of 30° with the horizontal. The rod is not allowed to slide down by flowing a current through it when a magnetic field of induction 0·25 T is acting on it in the vertical direction. The current flowing in the rod to keep it stationary is

(1) 14·76 A

(2) 7·14 A

(3) 11·32 A

(4) 5·98 A

3. An inductor 20 mH, a capacitor 100 μF and a resistor 50 Ω are connected in series across a source of emf, V = 10 sin 314 t. The power loss in the circuit is

(1) 2·74 W

(2) 0·79 W

(3) 1·13 W

(4) 0·43 W

4. A thin diamagnetic rod is placed vertically between the poles of an electromagnet. When the current in the electromagnet is switched on, then the diamagnetic rod is pushed up, out of the horizontal magnetic field. Hence the rod gains gravitational potential energy. The work required to do this comes from

(1) the lattice structure of the material of the rod

(2) the current source

(3) the induced electric field due to the changing magnetic field

(4) the magnetic field

5. The refractive index of the material of a prism is $\sqrt{2}$ and the angle of the prism is 30°. One of the two refracting surfaces of the prism is made a mirror inwards, by silver coating. A beam of monochromatic light entering the prism from the other face will retrace its path (after reflection from the silvered surface) if its angle of incidence on the prism is

(1) 30°

(2) 60°

(3) zero

(4) 45°

6. An em wave is propagating in a medium with a velocity $\vec{V} = V\hat{i}$. The instantaneous oscillating electric field of this em wave is along +y axis. Then the direction of oscillating magnetic field of the em wave will be along

(1) – y direction

(2) – z direction

(3) – x direction

(4) + z direction

7. An object is placed at a distance of 40 cm from a concave mirror of focal length 15 cm. If the object is displaced through a distance of 20 cm towards the mirror, the displacement of the image will be

(1) 30 cm towards the mirror

(2) 30 cm away from the mirror

(3) 36 cm towards the mirror

(4) 36 cm away from the mirror

8. The magnetic potential energy stored in a certain inductor is 25 mJ, when the current in the inductor is 60 mA. This inductor is of inductance

(1) 1·389 H

(2) 0·138 H

(3) 13·89 H

(4) 138·88 H

9. An electron of mass m with an initial velocity $\vec{V} = V_0 \hat{i}$ $(V_0 > 0)$ enters an electric field $\vec{E} = -E_0 \hat{i}$ $(E_0 = \text{constant} > 0)$ at t = 0. If λ_0 is its de-Broglie wavelength initially, then its de-Broglie wavelength at time t is

(1) $\lambda_0 t$

(2) $\dfrac{\lambda_0}{\left(1 + \dfrac{eE_0}{mV_0} t\right)}$

(3) λ_0

(4) $\lambda_0 \left(1 + \dfrac{eE_0}{mV_0} t\right)$

10. When the light of frequency $2\nu_0$ (where ν_0 is threshold frequency), is incident on a metal plate, the maximum velocity of electrons emitted is v_1. When the frequency of the incident radiation is increased to $5\nu_0$, the maximum velocity of electrons emitted from the same plate is v_2. The ratio of v_1 to v_2 is

(1) 4 : 1

(2) 1 : 2

(3) 2 : 1

(4) 1 : 4

11. For a radioactive material, half-life is 10 minutes. If initially there are 600 number of nuclei, the time taken (in minutes) for the disintegration of 450 nuclei is

(1) 30

(2) 20

(3) 15

(4) 10

12. The ratio of kinetic energy to the total energy of an electron in a Bohr orbit of the hydrogen atom, is

(1) 2 : – 1

(2) 1 : 1

(3) 1 : – 2

(4) 1 : – 1

13. Unpolarised light is incident from air on a plane surface of a material of refractive index 'μ'. At a particular angle of incidence 'i', it is found that the reflected and refracted rays are perpendicular to each other. Which of the following options is correct for this situation ?

(1) $i = \sin^{-1}\left(\dfrac{1}{\mu}\right)$

(2) Reflected light is polarised with its electric vector parallel to the plane of incidence

(3) $i = \tan^{-1}\left(\dfrac{1}{\mu}\right)$

(4) Reflected light is polarised with its electric vector perpendicular to the plane of incidence

14. In Young's double slit experiment the separation d between the slits is 2 mm, the wavelength λ of the light used is 5896 Å and distance D between the screen and slits is 100 cm. It is found that the angular width of the fringes is 0·20°. To increase the fringe angular width to 0·21° (with same λ and D) the separation between the slits needs to be changed to

(1) 2·1 mm

(2) 1·8 mm

(3) 1·7 mm

(4) 1·9 mm

15. An astronomical refracting telescope will have large angular magnification and high angular resolution, when it has an objective lens of

(1) large focal length and large diameter

(2) small focal length and large diameter

(3) small focal length and small diameter

(4) large focal length and small diameter

16. The power radiated by a black body is P and it radiates maximum energy at wavelength, λ_0. If the temperature of the black body is now changed so that it radiates maximum energy at wavelength $\frac{3}{4}\lambda_0$, the power radiated by it becomes nP. The value of n is

(1) $\frac{256}{81}$

(2) $\frac{3}{4}$

(3) $\frac{81}{256}$

(4) $\frac{4}{3}$

17. Two wires are made of the same material and have the same volume. The first wire has cross-sectional area A and the second wire has cross-sectional area 3A. If the length of the first wire is increased by Δl on applying a force F, how much force is needed to stretch the second wire by the same amount ?

(1) 4 F

(2) 9 F

(3) F

(4) 6 F

18. A small sphere of radius 'r' falls from rest in a viscous liquid. As a result, heat is produced due to viscous force. The rate of production of heat when the sphere attains its terminal velocity, is proportional to

(1) r^5

(2) r^3

(3) r^4

(4) r^2

19. A sample of 0·1 g of water at 100°C and normal pressure ($1{\cdot}013 \times 10^5$ Nm^{-2}) requires 54 cal of heat energy to convert to steam at 100°C. If the volume of the steam produced is 167·1 cc, the change in internal energy of the sample, is

(1) 42·2 J

(2) 104·3 J

(3) 84·5 J

(4) 208·7 J

20.

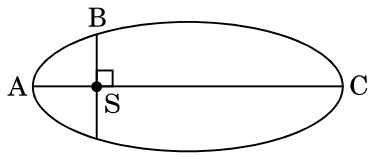

The kinetic energies of a planet in an elliptical orbit about the Sun, at positions A, B and C are K_A, K_B and K_C, respectively. AC is the major axis and SB is perpendicular to AC at the position of the Sun S as shown in the figure. Then

(1) $K_B < K_A < K_C$

(2) $K_A < K_B < K_C$

(3) $K_B > K_A > K_C$

(4) $K_A > K_B > K_C$

21. A solid sphere is in rolling motion. In rolling motion a body possesses translational kinetic energy (K_t) as well as rotational kinetic energy (K_r) simultaneously. The ratio $K_t : (K_t + K_r)$ for the sphere is

(1) 10 : 7

(2) 7 : 10

(3) 2 : 5

(4) 5 : 7

22. A solid sphere is rotating freely about its symmetry axis in free space. The radius of the sphere is increased keeping its mass same. Which of the following physical quantities would remain constant for the sphere ?

(1) Rotational kinetic energy

(2) Angular velocity

(3) Angular momentum

(4) Moment of inertia

23. If the mass of the Sun were ten times smaller and the universal gravitational constant were ten times larger in magnitude, which of the following is ***not*** correct ?

(1) Time period of a simple pendulum on the Earth would decrease.

(2) Raindrops will fall faster.

(3) 'g' on the Earth will not change.

(4) Walking on the ground would become more difficult.

24. The moment of the force, $\vec{F} = 4\hat{i} + 5\hat{j} - 6\hat{k}$ at (2, 0, – 3), about the point (2, – 2, – 2), is given by

(1) $-7\hat{i} - 8\hat{j} - 4\hat{k}$

(2) $-8\hat{i} - 4\hat{j} - 7\hat{k}$

(3) $-7\hat{i} - 4\hat{j} - 8\hat{k}$

(4) $-4\hat{i} - \hat{j} - 8\hat{k}$

25. A student measured the diameter of a small steel ball using a screw gauge of least count 0·001 cm. The main scale reading is 5 mm and zero of circular scale division coincides with 25 divisions above the reference level. If screw gauge has a zero error of – 0·004 cm, the correct diameter of the ball is

(1) 0·053 cm
(2) 0·521 cm
(3) 0·529 cm
(4) 0·525 cm

26.

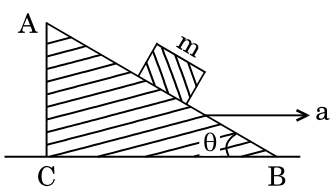

A block of mass m is placed on a smooth inclined wedge ABC of inclination θ as shown in the figure. The wedge is given an acceleration 'a' towards the right. The relation between a and θ for the block to remain stationary on the wedge is

(1) $a = g \cos\theta$

(2) $a = \dfrac{g}{\text{cosec}\,\theta}$

(3) $a = g \tan\theta$

(4) $a = \dfrac{g}{\sin\theta}$

27. A toy car with charge q moves on a frictionless horizontal plane surface under the influence of a uniform electric field $\vec{E}$. Due to the force $q\vec{E}$, its velocity increases from 0 to 6 m/s in one second duration. At that instant the direction of the field is reversed. The car continues to move for two more seconds under the influence of this field. The average velocity and the average speed of the toy car between 0 to 3 seconds are respectively

(1) 1 m/s, 3·5 m/s
(2) 2 m/s, 4 m/s
(3) 1·5 m/s, 3 m/s
(4) 1 m/s, 3 m/s

28. A tuning fork is used to produce resonance in a glass tube. The length of the air column in this tube can be adjusted by a variable piston. At room temperature of 27°C two successive resonances are produced at 20 cm and 73 cm of column length. If the frequency of the tuning fork is 320 Hz, the velocity of sound in air at 27°C is

(1) 350 m/s

(2) 330 m/s

(3) 300 m/s

(4) 339 m/s

29. The electrostatic force between the metal plates of an isolated parallel plate capacitor C having a charge Q and area A, is

(1) proportional to the square root of the distance between the plates.

(2) independent of the distance between the plates.

(3) inversely proportional to the distance between the plates.

(4) linearly proportional to the distance between the plates.

30. An electron falls from rest through a vertical distance h in a uniform and vertically upward directed electric field E. The direction of electric field is now reversed, keeping its magnitude the same. A proton is allowed to fall from rest in it through the same vertical distance h. The time of fall of the electron, in comparison to the time of fall of the proton is

(1) 10 times greater

(2) smaller

(3) equal

(4) 5 times greater

31. A pendulum is hung from the roof of a sufficiently high building and is moving freely to and fro like a simple harmonic oscillator. The acceleration of the bob of the pendulum is 20 m/s^2 at a distance of 5 m from the mean position. The time period of oscillation is

(1) 2 s

(2) 2π s

(3) 1 s

(4) π s

32. A battery consists of a variable number 'n' of identical cells (having internal resistance 'r' each) which are connected in series. The terminals of the battery are short-circuited and the current I is measured. Which of the graphs shows the correct relationship between I and n ?

(1) 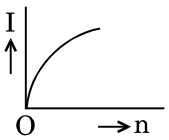

(2) 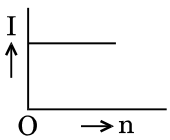

(3) 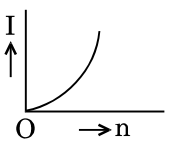

(4) 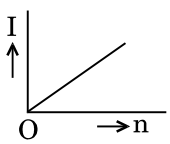

33. A carbon resistor of $(47 \pm 4{\cdot}7)$ kΩ is to be marked with rings of different colours for its identification. The colour code sequence will be

(1) Yellow – Green – Violet – Gold

(2) Violet – Yellow – Orange – Silver

(3) Green – Orange – Violet – Gold

(4) Yellow – Violet – Orange – Silver

34. A set of 'n' equal resistors, of value 'R' each, are connected in series to a battery of emf 'E' and internal resistance 'R'. The current drawn is I. Now, the 'n' resistors are connected in parallel to the same battery. Then the current drawn from battery becomes 10 I. The value of 'n' is

(1) 20

(2) 10

(3) 9

(4) 11

35. At what temperature will the rms speed of oxygen molecules become just sufficient for escaping from the Earth's atmosphere ?

(Given :

Mass of oxygen molecule (m) = $2{\cdot}76 \times 10^{-26}$ kg

Boltzmann's constant $k_B = 1{\cdot}38 \times 10^{-23}$ J K^{-1})

(1) $5{\cdot}016 \times 10^4$ K

(2) $2{\cdot}508 \times 10^4$ K

(3) $1{\cdot}254 \times 10^4$ K

(4) $8{\cdot}360 \times 10^4$ K

36.

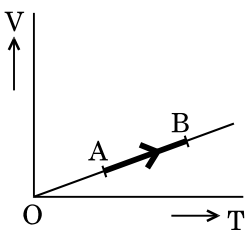

The volume (V) of a monatomic gas varies with its temperature (T), as shown in the graph. The ratio of work done by the gas, to the heat absorbed by it, when it undergoes a change from state A to state B, is

(1) $\frac{1}{3}$

(2) $\frac{2}{5}$

(3) $\frac{2}{7}$

(4) $\frac{2}{3}$

37. The fundamental frequency in an open organ pipe is equal to the third harmonic of a closed organ pipe. If the length of the closed organ pipe is 20 cm, the length of the open organ pipe is

(1) 12·5 cm

(2) 13·2 cm

(3) 16 cm

(4) 8 cm

38. The efficiency of an ideal heat engine working between the freezing point and boiling point of water, is

(1) 6·25%

(2) 26·8%

(3) 12·5%

(4) 20%

39. A moving block having mass m, collides with another stationary block having mass 4m. The lighter block comes to rest after collision. When the initial velocity of the lighter block is v, then the value of coefficient of restitution (e) will be

(1) 0·8

(2) 0·5

(3) 0·4

(4) 0·25

40.

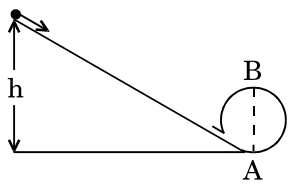

A body initially at rest and sliding along a frictionless track from a height h (as shown in the figure) just completes a vertical circle of diameter AB = D. The height h is equal to

(1) $\frac{7}{5}D$

(2) $\frac{3}{2}D$

(3) $\frac{5}{4}D$

(4) D

41. Three objects, A : (a solid sphere), B : (a thin circular disk) and C : (a circular ring), each have the same mass M and radius R. They all spin with the same angular speed ω about their own symmetry axes. The amounts of work (W) required to bring them to rest, would satisfy the relation

(1) $W_B > W_A > W_C$

(2) $W_C > W_B > W_A$

(3) $W_A > W_C > W_B$

(4) $W_A > W_B > W_C$

42. Which one of the following statements is ***incorrect*** ?

(1) Frictional force opposes the relative motion.

(2) Rolling friction is smaller than sliding friction.

(3) Coefficient of sliding friction has dimensions of length.

(4) Limiting value of static friction is directly proportional to normal reaction.

43.

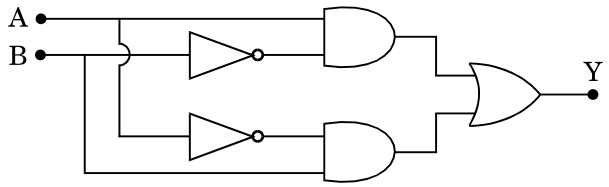

In the combination of the following gates the output Y can be written in terms of inputs A and B as

(1) $\overline{A.B} + A.B$

(2) $\overline{A.B}$

(3) $\overline{A+B}$

(4) $A.\bar{B} + \bar{A}.B$

44.

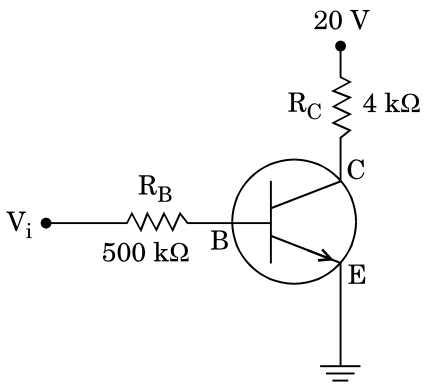

In the circuit shown in the figure, the input voltage V_i is 20 V, $V_{BE} = 0$ and $V_{CE} = 0$. The values of I_B, I_C and β are given by

(1) $I_B = 20\ \mu A,\ I_C = 5\ mA,\ \beta = 250$

(2) $I_B = 40\ \mu A,\ I_C = 10\ mA,\ \beta = 250$

(3) $I_B = 40\ \mu A,\ I_C = 5\ mA,\ \beta = 125$

(4) $I_B = 25\ \mu A,\ I_C = 5\ mA,\ \beta = 200$

45. In a p-n junction diode, change in temperature due to heating

(1) does not affect resistance of p-n junction

(2) affects only reverse resistance

(3) affects the overall V – I characteristics of p-n junction

(4) affects only forward resistance

46. Match the items given in Column I with those in Column II and select the ***correct*** option given below :

	Column I (Function)		*Column II (Part of Excretory System)*
a.	Ultrafiltration	i.	Henle's loop
b.	Concentration of urine	ii.	Ureter
c.	Transport of urine	iii.	Urinary bladder
d.	Storage of urine	iv.	Malpighian corpuscle
		v.	Proximal convoluted tubule

	a	**b**	**c**	**d**
(1)	v	iv	i	ii
(2)	iv	v	ii	iii
(3)	v	iv	i	iii
(4)	iv	i	ii	iii

47. Match the items given in Column I with those in Column II and select the ***correct*** option given below :

	Column I		*Column II*
a.	Glycosuria	i.	Accumulation of uric acid in joints
b.	Gout	ii.	Mass of crystallised salts within the kidney
c.	Renal calculi	iii.	Inflammation in glomeruli
d.	Glomerular nephritis	iv.	Presence of glucose in urine

	a	**b**	**c**	**d**
(1)	ii	iii	i	iv
(2)	iii	ii	iv	i
(3)	iv	i	ii	iii
(4)	i	ii	iii	iv

48. Which of the following is an amino acid derived hormone ?

(1) Estradiol

(2) Epinephrine

(3) Estriol

(4) Ecdysone

49. Which of the following hormones can play a significant role in osteoporosis ?

(1) Estrogen and Parathyroid hormone

(2) Aldosterone and Prolactin

(3) Parathyroid hormone and Prolactin

(4) Progesterone and Aldosterone

50. Which of the following structures or regions is ***incorrectly*** paired with its function ?

(1)	Hypothalamus	:	production of releasing hormones and regulation of temperature, hunger and thirst.
(2)	Medulla oblongata	:	controls respiration and cardiovascular reflexes.
(3)	Corpus callosum	:	band of fibers connecting left and right cerebral hemispheres.
(4)	Limbic system	:	consists of fibre tracts that interconnect different regions of brain; controls movement.

51. The transparent lens in the human eye is held in its place by

(1) smooth muscles attached to the iris

(2) ligaments attached to the ciliary body

(3) smooth muscles attached to the ciliary body

(4) ligaments attached to the iris

52. AGGTATCGCAT is a sequence from the coding strand of a gene. What will be the corresponding sequence of the transcribed mRNA ?

(1) ACCUAUGCGAU

(2) AGGUAUCGCAU

(3) UCCAUAGCGUA

(4) UGGTUTCGCAT

53. All of the following are part of an operon *except*

(1) an enhancer

(2) an operator

(3) a promoter

(4) structural genes

54. A woman has an X-linked condition on one of her X chromosomes. This chromosome can be inherited by

(1) Only grandchildren

(2) Only daughters

(3) Both sons and daughters

(4) Only sons

55. Match the items given in Column I with those in Column II and select the ***correct*** option given below :

	Column I		*Column II*
a.	Proliferative Phase	i.	Breakdown of endometrial lining
b.	Secretory Phase	ii.	Follicular Phase
c.	Menstruation	iii.	Luteal Phase

	a	**b**	**c**
(1)	ii	iii	i
(2)	iii	ii	i
(3)	iii	i	ii
(4)	i	iii	ii

56. According to Hugo de Vries, the mechanism of evolution is

(1) Phenotypic variations

(2) Multiple step mutations

(3) Minor mutations

(4) Saltation

57. Among the following sets of examples for divergent evolution, select the ***incorrect*** option :

(1) Brain of bat, man and cheetah

(2) Forelimbs of man, bat and cheetah

(3) Eye of octopus, bat and man

(4) Heart of bat, man and cheetah

58. The similarity of bone structure in the forelimbs of many vertebrates is an example of

(1) Convergent evolution

(2) Homology

(3) Adaptive radiation

(4) Analogy

59. Which of the following is ***not*** an autoimmune disease ?

(1) Alzheimer's disease

(2) Psoriasis

(3) Vitiligo

(4) Rheumatoid arthritis

60. Which of the following characteristics represent 'Inheritance of blood groups' in humans ?

a. Dominance

b. Co-dominance

c. Multiple allele

d. Incomplete dominance

e. Polygenic inheritance

(1) b, d and e

(2) b, c and e

(3) a, c and e

(4) a, b and c

61. Conversion of milk to curd improves its nutritional value by increasing the amount of

(1) Vitamin B_{12}

(2) Vitamin D

(3) Vitamin E

(4) Vitamin A

62. In which disease does mosquito transmitted pathogen cause chronic inflammation of lymphatic vessels ?

(1) Ringworm disease

(2) Elephantiasis

(3) Amoebiasis

(4) Ascariasis

63. All of the following are included in 'Ex-situ conservation' *except*

(1) Botanical gardens

(2) Wildlife safari parks

(3) Seed banks

(4) Sacred groves

64. Match the items given in Column I with those in Column II and select the ***correct*** option given below :

	Column I		*Column II*
a.	Eutrophication	i.	UV-B radiation
b.	Sanitary landfill	ii.	Deforestation
c.	Snow blindness	iii.	Nutrient enrichment
d.	Jhum cultivation	iv.	Waste disposal

	a	**b**	**c**	**d**
(1)	iii	iv	i	ii
(2)	ii	i	iii	iv
(3)	i	ii	iv	iii
(4)	i	iii	iv	ii

65. In a growing population of a country,

(1) reproductive and pre-reproductive individuals are equal in number.

(2) pre-reproductive individuals are more than the reproductive individuals.

(3) pre-reproductive individuals are less than the reproductive individuals.

(4) reproductive individuals are less than the post-reproductive individuals.

66. Which part of poppy plant is used to obtain the drug "Smack" ?

(1) Roots

(2) Flowers

(3) Leaves

(4) Latex

67. Which one of the following population interactions is widely used in medical science for the production of antibiotics ?

(1) Parasitism

(2) Commensalism

(3) Amensalism

(4) Mutualism

68. The contraceptive 'SAHELI'

(1) is an IUD.

(2) blocks estrogen receptors in the uterus, preventing eggs from getting implanted.

(3) is a post-coital contraceptive.

(4) increases the concentration of estrogen and prevents ovulation in females.

69. The amnion of mammalian embryo is derived from

(1) mesoderm and trophoblast

(2) ectoderm and mesoderm

(3) ectoderm and endoderm

(4) endoderm and mesoderm

70. The difference between spermiogenesis and spermiation is

(1) In spermiogenesis spermatozoa from sertoli cells are released into the cavity of seminiferous tubules, while in spermiation spermatozoa are formed.

(2) In spermiogenesis spermatids are formed, while in spermiation spermatozoa are formed.

(3) In spermiogenesis spermatozoa are formed, while in spermiation spermatozoa are released from sertoli cells into the cavity of seminiferous tubules.

(4) In spermiogenesis spermatozoa are formed, while in spermiation spermatids are formed.

71. Hormones secreted by the placenta to maintain pregnancy are

(1) hCG, hPL, progestogens, estrogens

(2) hCG, hPL, progestogens, prolactin

(3) hCG, progestogens, estrogens, glucocorticoids

(4) hCG, hPL, estrogens, relaxin, oxytocin

72. Match the items given in Column I with those in Column II and select the ***correct*** option given below :

	Column I		*Column II*
a.	Tricuspid valve	i.	Between left atrium and left ventricle
b.	Bicuspid valve	ii.	Between right ventricle and pulmonary artery
c.	Semilunar valve	iii.	Between right atrium and right ventricle

	a	**b**	**c**
(1)	i	ii	iii
(2)	iii	i	ii
(3)	ii	i	iii
(4)	i	iii	ii

73. Match the items given in Column I with those in Column II and select the ***correct*** option given below :

	Column I		*Column II*
a.	Tidal volume	i.	2500 – 3000 mL
b.	Inspiratory Reserve volume	ii.	1100 – 1200 mL
c.	Expiratory Reserve volume	iii.	500 – 550 mL
d.	Residual volume	iv.	1000 – 1100 mL

	a	**b**	**c**	**d**
(1)	i	iv	ii	iii
(2)	iii	ii	i	iv
(3)	iv	iii	ii	i
(4)	iii	i	iv	ii

74. Which of the following options correctly represents the lung conditions in asthma and emphysema, respectively ?

(1) Increased respiratory surface; Inflammation of bronchioles

(2) Inflammation of bronchioles; Decreased respiratory surface

(3) Decreased respiratory surface; Inflammation of bronchioles

(4) Increased number of bronchioles; Increased respiratory surface

75. Match the items given in Column I with those in Column II and select the ***correct*** option given below :

	Column I		*Column II*
a.	Fibrinogen	i.	Osmotic balance
b.	Globulin	ii.	Blood clotting
c.	Albumin	iii.	Defence mechanism

	a	**b**	**c**
(1)	i	iii	ii
(2)	iii	ii	i
(3)	ii	iii	i
(4)	i	ii	iii

76. Which of the following is an occupational respiratory disorder ?

(1) Botulism

(2) Anthracis

(3) Emphysema

(4) Silicosis

77. Calcium is important in skeletal muscle contraction because it

(1) detaches the myosin head from the actin filament.

(2) binds to troponin to remove the masking of active sites on actin for myosin.

(3) prevents the formation of bonds between the myosin cross bridges and the actin filament.

(4) activates the myosin ATPase by binding to it.

78. Which of the following gastric cells indirectly help in erythropoiesis ?

(1) Goblet cells

(2) Chief cells

(3) Parietal cells

(4) Mucous cells

79. Which one of these animals is ***not*** a homeotherm ?

(1) *Camelus*

(2) *Macropus*

(3) *Psittacula*

(4) *Chelone*

80. Identify the vertebrate group of animals characterized by crop and gizzard in its digestive system.

(1) Aves

(2) Amphibia

(3) Osteichthyes

(4) Reptilia

81. Ciliates differ from all other protozoans in

(1) using pseudopodia for capturing prey

(2) using flagella for locomotion

(3) having two types of nuclei

(4) having a contractile vacuole for removing excess water

82. Which of the following animals does ***not*** undergo metamorphosis ?

(1) Moth

(2) Earthworm

(3) Starfish

(4) Tunicate

83. Which of the following organisms are known as chief producers in the oceans ?

(1) Cyanobacteria

(2) Dinoflagellates

(3) Euglenoids

(4) Diatoms

84. Which of the following features is used to identify a male cockroach from a female cockroach ?

(1) Forewings with darker tegmina

(2) Presence of a boat shaped sternum on the 9th abdominal segment

(3) Presence of anal cerci

(4) Presence of caudal styles

85. Nissl bodies are mainly composed of

(1) Nucleic acids and SER

(2) Proteins and lipids

(3) Free ribosomes and RER

(4) DNA and RNA

86. Which of the following events does ***not*** occur in rough endoplasmic reticulum ?

(1) Cleavage of signal peptide

(2) Protein folding

(3) Phospholipid synthesis

(4) Protein glycosylation

87. Which of these statements is ***incorrect*** ?

(1) Glycolysis operates as long as it is supplied with NAD that can pick up hydrogen atoms.

(2) Enzymes of TCA cycle are present in mitochondrial matrix.

(3) Oxidative phosphorylation takes place in outer mitochondrial membrane.

(4) Glycolysis occurs in cytosol.

88. Which of the following terms describe human dentition ?

(1) Pleurodont, Monophyodont, Homodont

(2) Thecodont, Diphyodont, Homodont

(3) Pleurodont, Diphyodont, Heterodont

(4) Thecodont, Diphyodont, Heterodont

89. Many ribosomes may associate with a single mRNA to form multiple copies of a polypeptide simultaneously. Such strings of ribosomes are termed as

(1) Plastidome

(2) Polysome

(3) Nucleosome

(4) Polyhedral bodies

90. Select the ***incorrect*** match :

(1) Submetacentric chromosomes – L-shaped chromososmes

(2) Lampbrush chromosomes – Diplotene bivalents

(3) Polytene chromosomes – Oocytes of amphibians

(4) Allosomes – Sex chromosomes

91. Pneumatophores occur in
(1) Carnivorous plants
(2) Halophytes
(3) Submerged hydrophytes
(4) Free-floating hydrophytes

92. Sweet potato is a modified
(1) Tap root
(2) Stem
(3) Rhizome
(4) Adventitious root

93. Which of the following statements is ***correct*** ?
(1) Horsetails are gymnosperms.
(2) Ovules are not enclosed by ovary wall in gymnosperms.
(3) Stems are usually unbranched in both *Cycas* and *Cedrus*.
(4) *Selaginella* is heterosporous, while *Salvinia* is homosporous.

94. Casparian strips occur in
(1) Cortex
(2) Epidermis
(3) Endodermis
(4) Pericycle

95. Secondary xylem and phloem in dicot stem are produced by
(1) Phellogen
(2) Apical meristems
(3) Axillary meristems
(4) Vascular cambium

96. Select the ***wrong*** statement :
(1) Pseudopodia are locomotory and feeding structures in Sporozoans.
(2) Cell wall is present in members of Fungi and Plantae.
(3) Mitochondria are the powerhouse of the cell in all kingdoms except Monera.
(4) Mushrooms belong to Basidiomycetes.

97. Plants having little or no secondary growth are
(1) Conifers
(2) Grasses
(3) Cycads
(4) Deciduous angiosperms

98. Which of the following pairs is ***wrongly*** matched ?
(1) XO type sex determination : Grasshopper
(2) Starch synthesis in pea : Multiple alleles
(3) T.H. Morgan : Linkage
(4) ABO blood grouping : Co-dominance

99. Select the ***correct*** statement :
(1) Spliceosomes take part in translation.
(2) Franklin Stahl coined the term "linkage".
(3) Transduction was discovered by S. Altman.
(4) Punnett square was developed by a British scientist.

100. The experimental proof for semiconservative replication of DNA was first shown in a
(1) Plant
(2) Fungus
(3) Virus
(4) Bacterium

101. Select the ***correct*** match :
(1) Matthew Meselson and F. Stahl – *Pisum sativum*
(2) Alec Jeffreys – *Streptococcus pneumoniae*
(3) Francois Jacob and Jacques Monod – *Lac* operon
(4) Alfred Hershey and Martha Chase – TMV

102. Offsets are produced by
(1) Parthenocarpy
(2) Meiotic divisions
(3) Parthenogenesis
(4) Mitotic divisions

103. Which of the following flowers only once in its life-time ?
(1) Mango
(2) Bamboo species
(3) Papaya
(4) Jackfruit

104. Which of the following has proved helpful in preserving pollen as fossils ?
(1) Oil content
(2) Pollenkitt
(3) Sporopollenin
(4) Cellulosic intine

105. World Ozone Day is celebrated on

(1) 16th September

(2) 5th June

(3) 22nd April

(4) 21st April

106. Natality refers to

(1) Number of individuals leaving the habitat

(2) Death rate

(3) Number of individuals entering a habitat

(4) Birth rate

107. What type of ecological pyramid would be obtained with the following data ?

Secondary consumer : 120 g

Primary consumer : 60 g

Primary producer : 10 g

(1) Upright pyramid of numbers

(2) Inverted pyramid of biomass

(3) Upright pyramid of biomass

(4) Pyramid of energy

108. Which of the following is a secondary pollutant ?

(1) SO_2

(2) CO

(3) O_3

(4) CO_2

109. Niche is

(1) the range of temperature that the organism needs to live

(2) all the biological factors in the organism's environment

(3) the functional role played by the organism where it lives

(4) the physical space where an organism lives

110. In stratosphere, which of the following elements acts as a catalyst in degradation of ozone and release of molecular oxygen ?

(1) Fe

(2) Carbon

(3) Oxygen

(4) Cl

111. The correct order of steps in Polymerase Chain Reaction (PCR) is

(1) Denaturation, Extension, Annealing

(2) Extension, Denaturation, Annealing

(3) Denaturation, Annealing, Extension

(4) Annealing, Extension, Denaturation

112. In India, the organisation responsible for assessing the safety of introducing genetically modified organisms for public use is

(1) Research Committee on Genetic Manipulation (RCGM)

(2) Indian Council of Medical Research (ICMR)

(3) Genetic Engineering Appraisal Committee (GEAC)

(4) Council for Scientific and Industrial Research (CSIR)

113. Which of the following is commonly used as a vector for introducing a DNA fragment in human lymphocytes ?

(1) λ phage

(2) Retrovirus

(3) pBR 322

(4) Ti plasmid

114. Use of bioresources by multinational companies and organisations without authorisation from the concerned country and its people is called

(1) Biodegradation

(2) Bio-infringement

(3) Bioexploitation

(4) Biopiracy

115. A 'new' variety of rice was patented by a foreign company, though such varieties have been present in India for a long time. This is related to

(1) Lerma Rojo

(2) Co-667

(3) Basmati

(4) Sharbati Sonora

116. Select the ***correct*** match :

(1) T.H. Morgan – Transduction

(2) Ribozyme – Nucleic acid

(3) G. Mendel – Transformation

(4) $F_2 \times$ Recessive parent – Dihybrid cross

117. Which of the following elements is responsible for maintaining turgor in cells ?
(1) Potassium
(2) Magnesium
(3) Calcium
(4) Sodium

118. Which one of the following plants shows a very close relationship with a species of moth, where none of the two can complete its life cycle without the other ?
(1) Banana
(2) *Hydrilla*
(3) *Viola*
(4) *Yucca*

119. Pollen grains can be stored for several years in liquid nitrogen having a temperature of
(1) – 196°C
(2) – 120°C
(3) – 160°C
(4) – 80°C

120. Double fertilization is
(1) Fusion of two male gametes with one egg
(2) Fusion of two male gametes of a pollen tube with two different eggs
(3) Syngamy and triple fusion
(4) Fusion of one male gamete with two polar nuclei

121. Oxygen is ***not*** produced during photosynthesis by
(1) *Cycas*
(2) Green sulphur bacteria
(3) *Chara*
(4) *Nostoc*

122. What is the role of NAD^+ in cellular respiration ?
(1) It is a nucleotide source for ATP synthesis.
(2) It functions as an enzyme.
(3) It is the final electron acceptor for anaerobic respiration.
(4) It functions as an electron carrier.

123. In which of the following forms is iron absorbed by plants ?
(1) Free element
(2) Ferric
(3) Both ferric and ferrous
(4) Ferrous

124. The Golgi complex participates in
(1) Respiration in bacteria
(2) Fatty acid breakdown
(3) Activation of amino acid
(4) Formation of secretory vesicles

125. The two functional groups characteristic of sugars are
(1) carbonyl and phosphate
(2) hydroxyl and methyl
(3) carbonyl and hydroxyl
(4) carbonyl and methyl

126. Which among the following is ***not*** a prokaryote ?
(1) *Nostoc*
(2) *Saccharomyces*
(3) *Oscillatoria*
(4) *Mycobacterium*

127. Stomatal movement is ***not*** affected by
(1) O_2 concentration
(2) Temperature
(3) CO_2 concentration
(4) Light

128. Which of the following is ***not*** a product of light reaction of photosynthesis ?
(1) NADPH
(2) ATP
(3) Oxygen
(4) NADH

129. Which of the following is true for nucleolus ?
(1) It takes part in spindle formation.
(2) Larger nucleoli are present in dividing cells.
(3) It is a site for active ribosomal RNA synthesis.
(4) It is a membrane-bound structure.

130. The stage during which separation of the paired homologous chromosomes begins is
(1) Diakinesis
(2) Pachytene
(3) Zygotene
(4) Diplotene

131. Stomata in grass leaf are
(1) Rectangular
(2) Dumb-bell shaped
(3) Barrel shaped
(4) Kidney shaped

132. Match the items given in Column I with those in Column II and select the ***correct*** option given below :

	Column I		*Column II*
a.	Herbarium	i.	It is a place having a collection of preserved plants and animals.
b.	Key	ii.	A list that enumerates methodically all the species found in an area with brief description aiding identification.
c.	Museum	iii.	Is a place where dried and pressed plant specimens mounted on sheets are kept.
d.	Catalogue	iv.	A booklet containing a list of characters and their alternates which are helpful in identification of various taxa.

	a	**b**	**c**	**d**
(1)	ii	iv	iii	i
(2)	i	iv	iii	ii
(3)	iii	iv	i	ii
(4)	iii	ii	i	iv

133. Which one is ***wrongly*** matched ?

(1) Gemma cups – *Marchantia*

(2) Uniflagellate gametes – *Polysiphonia*

(3) Unicellular organism – *Chlorella*

(4) Biflagellate zoospores – Brown algae

134. After karyogamy followed by meiosis, spores are produced exogenously in

(1) *Agaricus*

(2) *Neurospora*

(3) *Saccharomyces*

(4) *Alternaria*

135. Winged pollen grains are present in

(1) Mango

(2) Mustard

(3) *Pinus*

(4) *Cycas*

136. In which case is the number of molecules of water maximum ?

(1) 0·00224 L of water vapours at 1 atm and 273 K

(2) 18 mL of water

(3) 10^{-3} mol of water

(4) 0·18 g of water

137. The correct difference between first- and second-order reactions is that

(1) a first-order reaction can be catalyzed; a second-order reaction cannot be catalyzed

(2) the rate of a first-order reaction does not depend on reactant concentrations; the rate of a second-order reaction does depend on reactant concentrations

(3) the rate of a first-order reaction does depend on reactant concentrations; the rate of a second-order reaction does not depend on reactant concentrations

(4) the half-life of a first-order reaction does not depend on $[A]_0$; the half-life of a second-order reaction does depend on $[A]_0$

138.

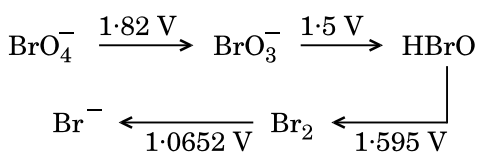

Consider the change in oxidation state of Bromine corresponding to different emf values as shown in the diagram below :

Then the species undergoing disproportionation is

(1) Br_2

(2) BrO_3^-

(3) HBrO

(4) BrO_4^-

139. Among CaH_2, BeH_2, BaH_2, the order of ionic character is

(1) $BeH_2 < BaH_2 < CaH_2$

(2) $BeH_2 < CaH_2 < BaH_2$

(3) $BaH_2 < BeH_2 < CaH_2$

(4) $CaH_2 < BeH_2 < BaH_2$

140. Which one of the following ions exhibits d-d transition and paramagnetism as well ?

(1) MnO_4^-

(2) CrO_4^{2-}

(3) MnO_4^{2-}

(4) $Cr_2O_7^{2-}$

141. Iron carbonyl, $Fe(CO)_5$ is

(1) trinuclear

(2) tetranuclear

(3) dinuclear

(4) mononuclear

142. Match the metal ions given in Column I with the spin magnetic moments of the ions given in Column II and assign the ***correct*** code :

	Column I		*Column II*
a.	Co^{3+}	i.	$\sqrt{8}$ B.M.
b.	Cr^{3+}	ii.	$\sqrt{35}$ B.M.
c.	Fe^{3+}	iii.	$\sqrt{3}$ B.M.
d.	Ni^{2+}	iv.	$\sqrt{24}$ B.M.
		v.	$\sqrt{15}$ B.M.

	a	**b**	**c**	**d**
(1)	iv	i	ii	iii
(2)	iv	v	ii	i
(3)	iii	v	i	ii
(4)	i	ii	iii	iv

143. The geometry and magnetic behaviour of the complex $[Ni(CO)_4]$ are

(1) square planar geometry and paramagnetic

(2) square planar geometry and diamagnetic

(3) tetrahedral geometry and paramagnetic

(4) tetrahedral geometry and diamagnetic

144. The type of isomerism shown by the complex $[CoCl_2(en)_2]$ is

(1) Ionization isomerism

(2) Geometrical isomerism

(3) Linkage isomerism

(4) Coordination isomerism

145. The difference between amylose and amylopectin is

(1) Amylopectin have $1 \rightarrow 4$ α-linkage and $1 \rightarrow 6$ β-linkage

(2) Amylopectin have $1 \rightarrow 4$ α-linkage and $1 \rightarrow 6$ α-linkage

(3) Amylose is made up of glucose and galactose

(4) Amylose have $1 \rightarrow 4$ α-linkage and $1 \rightarrow 6$ β-linkage

146. Regarding cross-linked or network polymers, which of the following statements is ***incorrect*** ?

(1) Examples are bakelite and melamine.

(2) They contain covalent bonds between various linear polymer chains.

(3) They contain strong covalent bonds in their polymer chains.

(4) They are formed from bi- and tri-functional monomers.

147. Nitration of aniline in strong acidic medium also gives m-nitroaniline because

(1) In absence of substituents nitro group always goes to m-position.

(2) In spite of substituents nitro group always goes to only m-position.

(3) In acidic (strong) medium aniline is present as anilinium ion.

(4) In electrophilic substitution reactions amino group is meta directive.

148. Which of the following oxides is most acidic in nature ?

(1) BaO

(2) MgO

(3) CaO

(4) BeO

149. A mixture of 2·3 g formic acid and 4·5 g oxalic acid is treated with conc. H_2SO_4. The evolved gaseous mixture is passed through KOH pellets. Weight (in g) of the remaining product at STP will be

(1) 2·8

(2) 1·4

(3) 4·4

(4) 3·0

150. Hydrocarbon (A) reacts with bromine by substitution to form an alkyl bromide which by Wurtz reaction is converted to gaseous hydrocarbon containing less than four carbon atoms. (A) is

(1) $CH_3 - CH_3$

(2) $CH \equiv CH$

(3) CH_4

(4) $CH_2 = CH_2$

151. Which oxide of nitrogen is ***not*** a common pollutant introduced into the atmosphere both due to natural and human activity ?

(1) N_2O

(2) N_2O_5

(3) NO

(4) NO_2

152. The compound C_7H_8 undergoes the following reactions :

$$C_7H_8 \xrightarrow{3\ Cl_2\ /\ \Delta} A \xrightarrow{Br_2\ /\ Fe} B \xrightarrow{Zn\ /\ HCl} C$$

The product 'C' is

(1) 3-bromo-2,4,6-trichlorotoluene

(2) *m*-bromotoluene

(3) *p*-bromotoluene

(4) *o*-bromotoluene

153. The compound A on treatment with Na gives B, and with PCl_5 gives C. B and C react together to give diethyl ether. A, B and C are in the order

(1) C_2H_5Cl, C_2H_6, C_2H_5OH

(2) C_2H_5OH, C_2H_6, C_2H_5Cl

(3) C_2H_5OH, C_2H_5ONa, C_2H_5Cl

(4) C_2H_5OH, C_2H_5Cl, C_2H_5ONa

154. Which of the following carbocations is expected to be most stable ?

(1) 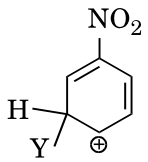

(2) 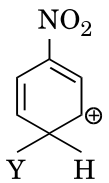

(3) 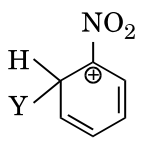

(4) 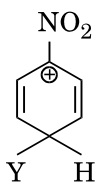

155. Which of the following is correct with respect to – I effect of the substituents ? (R = alkyl)

(1) $-NH_2 > -OR > -F$

(2) $-NH_2 < -OR < -F$

(3) $-NR_2 > -OR > -F$

(4) $-NR_2 < -OR < -F$

156. Which of the following molecules represents the order of hybridisation sp^2, sp^2, sp, sp from left to right atoms ?

(1) $CH_2 = CH - CH = CH_2$

(2) $HC \equiv C - C \equiv CH$

(3) $CH_3 - CH = CH - CH_3$

(4) $CH_2 = CH - C \equiv CH$

157. Carboxylic acids have higher boiling points than aldehydes, ketones and even alcohols of comparable molecular mass. It is due to their

(1) more extensive association of carboxylic acid via van der Waals force of attraction

(2) formation of intramolecular H-bonding

(3) formation of intermolecular H-bonding

(4) formation of carboxylate ion

158. Compound A, $C_8H_{10}O$, is found to react with NaOI (produced by reacting Y with NaOH) and yields a yellow precipitate with characteristic smell.

A and Y are respectively

(1) 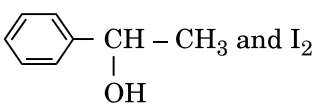

(2) 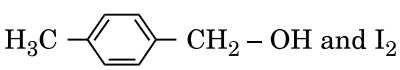

(3) 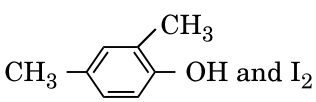

(4) 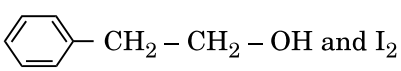

159.

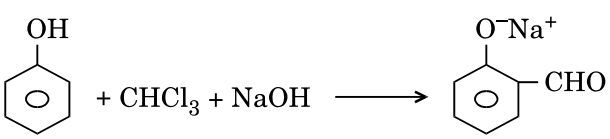

In the reaction

the electrophile involved is

(1) dichloromethyl anion ($\overset{\ominus}{C}HCl_2$)

(2) dichloromethyl cation ($\overset{\oplus}{C}HCl_2$)

(3) dichlorocarbene ($:CCl_2$)

(4) formyl cation ($\overset{\oplus}{C}HO$)

160.

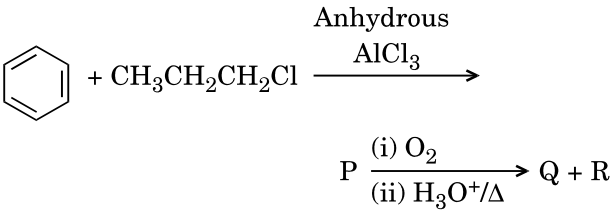

Identify the major products P, Q and R in the following sequence of reactions :

	P	Q	R
(1)	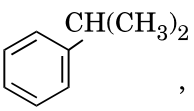	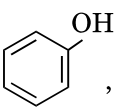	$CH_3CH(OH)CH_3$
(2)	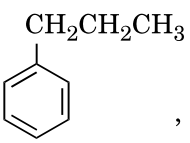	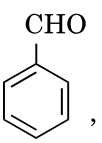	$CH_3CH_2 - OH$
(3)	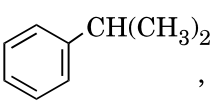	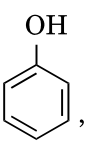	$CH_3 - CO - CH_3$
(4)	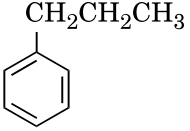	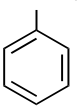	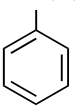

161. Which of the following compounds can form a zwitterion ?

(1) Benzoic acid

(2) Aniline

(3) Glycine

(4) Acetanilide

162. The correct order of atomic radii in group 13 elements is

(1) B < Ga < Al < Tl < In

(2) B < Al < In < Ga < Tl

(3) B < Ga < Al < In < Tl

(4) B < Al < Ga < In < Tl

163. Which one of the following elements is unable to form MF_6^{3-} ion ?

(1) B

(2) Ga

(3) In

(4) Al

164. The correct order of N-compounds in its decreasing order of oxidation states is

(1) HNO_3, NH_4Cl, NO, N_2

(2) HNO_3, NO, N_2, NH_4Cl

(3) NH_4Cl, N_2, NO, HNO_3

(4) HNO_3, NO, NH_4Cl, N_2

165. Which of the following statements is ***not*** true for halogens ?

(1) All but fluorine show positive oxidation states.

(2) All form monobasic oxyacids.

(3) Chlorine has the highest electron-gain enthalpy.

(4) All are oxidizing agents.

166. In the structure of ClF_3, the number of lone pairs of electrons on central atom 'Cl' is

(1) four

(2) one

(3) three

(4) two

167. Considering Ellingham diagram, which of the following metals can be used to reduce alumina ?

(1) Mg

(2) Fe

(3) Cu

(4) Zn

168. For the redox reaction

$$MnO_4^- + C_2O_4^{2-} + H^+ \longrightarrow Mn^{2+} + CO_2 + H_2O$$

the correct coefficients of the reactants for the balanced equation are

	MnO_4^-	$C_2O_4^{2-}$	H^+
(1)	2	16	5
(2)	16	5	2
(3)	5	16	2
(4)	2	5	16

169. The bond dissociation energies of X_2, Y_2 and XY are in the ratio of 1 : 0·5 : 1. ΔH for the formation of XY is – 200 kJ mol^{-1}. The bond dissociation energy of X_2 will be

(1) 800 kJ mol^{-1}

(2) 200 kJ mol^{-1}

(3) 400 kJ mol^{-1}

(4) 100 kJ mol^{-1}

170. The correction factor 'a' to the ideal gas equation corresponds to

(1) electric field present between the gas molecules

(2) density of the gas molecules

(3) forces of attraction between the gas molecules

(4) volume of the gas molecules

171. Which one of the following conditions will favour maximum formation of the product in the reaction,

$$A_2(g) + B_2(g) \rightleftharpoons X_2(g) \quad \Delta_r H = -X \text{ kJ ?}$$

(1) High temperature and high pressure

(2) Low temperature and high pressure

(3) High temperature and low pressure

(4) Low temperature and low pressure

172. When initial concentration of the reactant is doubled, the half-life period of a zero order reaction

(1) is tripled

(2) is halved

(3) remains unchanged

(4) is doubled

173. Given van der Waals constant for NH_3, H_2, O_2 and CO_2 are respectively 4·17, 0·244, 1·36 and 3·59, which one of the following gases is most easily liquefied ?

(1) O_2

(2) NH_3

(3) CO_2

(4) H_2

174. Following solutions were prepared by mixing different volumes of NaOH and HCl of different concentrations :

a. 60 mL $\frac{M}{10}$ HCl + 40 mL $\frac{M}{10}$ NaOH

b. 55 mL $\frac{M}{10}$ HCl + 45 mL $\frac{M}{10}$ NaOH

c. 75 mL $\frac{M}{5}$ HCl + 25 mL $\frac{M}{5}$ NaOH

d. 100 mL $\frac{M}{10}$ HCl + 100 mL $\frac{M}{10}$ NaOH

pH of which one of them will be equal to 1 ?

(1) d

(2) b

(3) c

(4) a

175. On which of the following properties does the coagulating power of an ion depend ?

(1) Both magnitude and sign of the charge on the ion

(2) The magnitude of the charge on the ion alone

(3) The sign of charge on the ion alone

(4) Size of the ion alone

176. The solubility of $BaSO_4$ in water is $2{\cdot}42 \times 10^{-3}$ gL^{-1} at 298 K. The value of its solubility product (K_{sp}) will be

(Given molar mass of $BaSO_4$ = 233 g mol^{-1})

(1) $1{\cdot}08 \times 10^{-14}$ mol^2 L^{-2}

(2) $1{\cdot}08 \times 10^{-10}$ mol^2 L^{-2}

(3) $1{\cdot}08 \times 10^{-8}$ mol^2 L^{-2}

(4) $1{\cdot}08 \times 10^{-12}$ mol^2 L^{-2}

177. Magnesium reacts with an element (X) to form an ionic compound. If the ground state electronic configuration of (X) is $1s^2\ 2s^2\ 2p^3$, the simplest formula for this compound is

(1) Mg_2X

(2) Mg_2X_3

(3) Mg_3X_2

(4) MgX_2

178. Iron exhibits bcc structure at room temperature. Above 900°C, it transforms to fcc structure. The ratio of density of iron at room temperature to that at 900°C (assuming molar mass and atomic radii of iron remains constant with temperature) is

(1) $\frac{3\sqrt{3}}{4\sqrt{2}}$

(2) $\frac{\sqrt{3}}{\sqrt{2}}$

(3) $\frac{1}{2}$

(4) $\frac{4\sqrt{3}}{3\sqrt{2}}$

179. Which one is a ***wrong*** statement ?

(1) The electronic configuration of N atom is

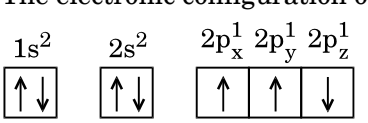

(2) Total orbital angular momentum of electron in 's' orbital is equal to zero.

(3) The value of m for d_{z^2} is zero.

(4) An orbital is designated by three quantum numbers while an electron in an atom is designated by four quantum numbers.

180. Consider the following species :

CN^+, CN^-, NO and CN

Which one of these will have the highest bond order ?

(1) CN^+

(2) NO

(3) CN

(4) CN^-

SPACE FOR ROUGH WORK

SPACE FOR ROUGH WORK

Read carefully the following instructions :

1. Each candidate must show on demand his/her Admit Card to the Invigilator.

2. No candidate, without special permission of the Superintendent or Invigilator, would leave his/her seat.

3. The candidates should not leave the Examination Hall without handing over their Answer Sheet to the Invigilator on duty and sign the Attendance Sheet twice. **Cases where a candidate has not signed the Attendance Sheet second time will be deemed not to have handed over the Answer Sheet and dealt with as an unfair means case.**

4. Use of Electronic/Manual Calculator is prohibited.

5. The candidates are governed by all Rules and Regulations of the examination with regard to their conduct in the Examination Hall. All cases of unfair means will be dealt with as per Rules and Regulations of this examination.

6. No part of the Test Booklet and Answer Sheet shall be detached under any circumstances.

7. The candidates will write the Correct Test Booklet Code as given in the Test Booklet/Answer Sheet in the Attendance Sheet.

BOOKLET CODE - CHLAA (HH)

Q.No.	Answer
1.	(1)
2.	(3)
3.	(2)
4.	(2)
5.	(4)
6.	(4)
7.	(4)
8.	(3)
9.	(2)
10.	(2)
11.	(2)
12.	(4)
13.	(4)
14.	(4)
15.	(1)
16.	(1)
17.	(2)
18.	(1)
19.	(4)
20.	(4)
21.	(4)
22.	(3)
23.	(3)
24.	(3)
25.	(3)
26.	(3)
27.	(4)
28.	(4)
29.	(2)
30.	(2)
31.	(4)
32.	(2)
33.	(4)
34.	(2)
35.	(4)
36.	(2)
37.	(2)
38.	(2)
39.	(4)
40.	(3)
41.	(2)
42.	(3)
43.	(4)
44.	(3)
45.	(3)

Q.No.	Answer
46.	(4)
47.	(3)
48.	(2)
49.	(1)
50.	(4)
51.	(2)
52.	(2)
53.	(1)
54.	(3)
55.	(1)
56.	(4)
57.	(3)
58.	(2)
59.	(1)
60.	(4)
61.	(1)
62.	(2)
63.	(4)
64.	(1)
65.	(2)
66.	(4)
67.	(3)
68.	(2)
69.	(2)
70.	(3)
71.	(1)
72.	(2)
73.	(4)
74.	(2)
75.	(3)
76.	(4)
77.	(2)
78.	(3)
79.	(4)
80.	(1)
81.	(3)
82.	(2)
83.	(4)
84.	(4)
85.	(3)
86.	(3)
87.	(3)
88.	(4)
89.	(2)
90.	(3)

Q.No.	Answer
91.	(2)
92.	(4)
93.	(2)
94.	(3)
95.	(4)
96.	(1)
97.	(2)
98.	(2)
99.	(4)
100.	(4)
101.	(3)
102.	(2)
103.	(2)
104.	(3)
105.	(1)
106.	(4)
107.	(2)
108.	(3)
109.	(3)
110.	(4)
111.	(3)
112.	(3)
113.	(2)
114.	(4)
115.	(3)
116.	(2)
117.	(1)
118.	(4)
119.	(1)
120.	(3)
121.	(2)
122.	(4)
123.	(2)
124.	(4)
125.	(3)
126.	(2)
127.	(1)
128.	(4)
129.	(3)
130.	(4)
131.	(2)
132.	(3)
133.	(2)
134.	(1)
135.	(3)

Q.No.	Answer
136.	(2)
137.	(4)
138.	(3)
139.	(2)
140.	(3)
141.	(4)
142.	(2)
143.	(4)
144.	(2)
145.	(2)
146.	(3)
147.	(3)
148.	(4)
149.	(1)
150.	(3)
151.	(2)
152.	(2)
153.	(3)
154.	(1)
155.	(2)*
156.	(4)
157.	(3)
158.	(1)
159.	(3)
160.	(3)
161.	(3)
162.	(3)
163.	(1)
164.	(2)
165.	(1)
166.	(4)
167.	(1)
168.	(4)
169.	(1)
170.	(3)
171.	(2)
172.	(4)
173.	(2)
174.	(3)
175.	(1)
176.	(2)
177.	(3)
178.	(1)
179.	(1)
180.	(4)